**1**

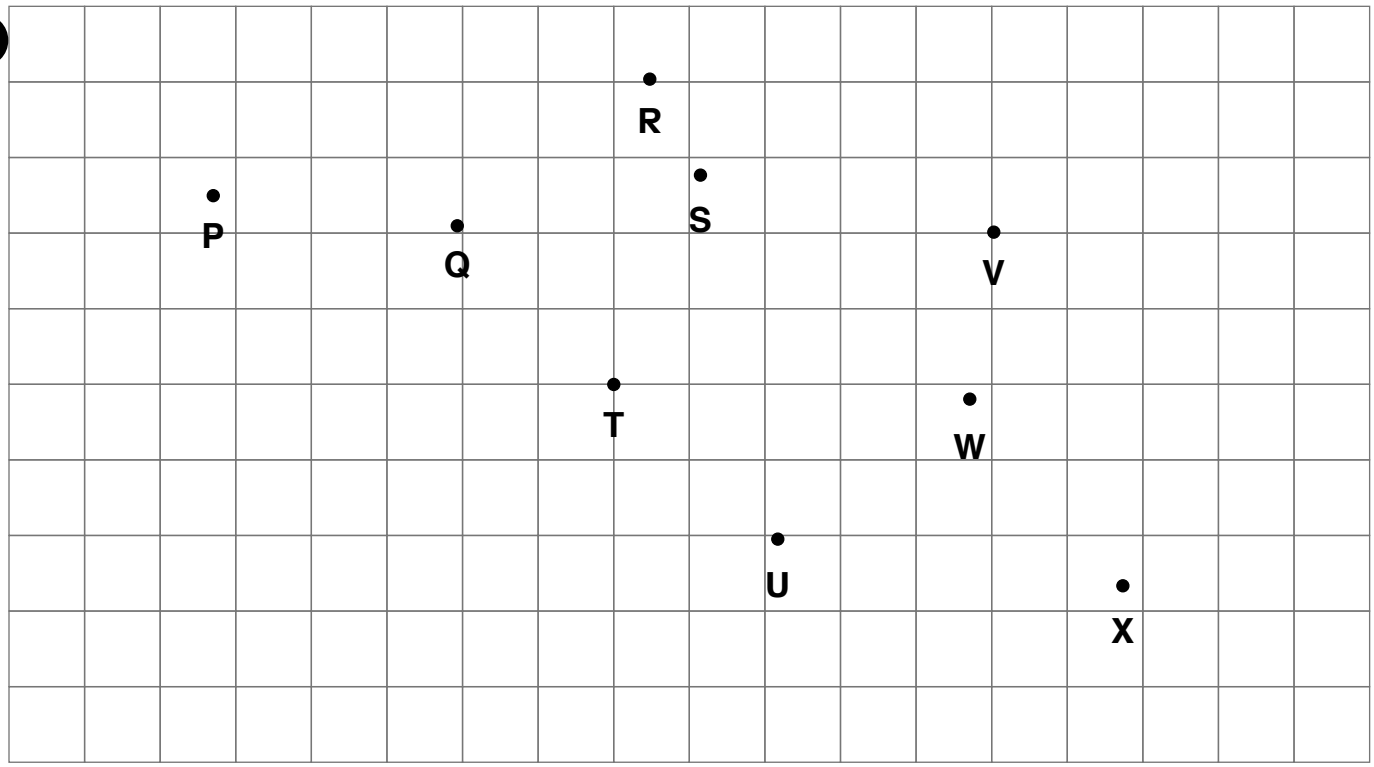


Use a compass to find all the points above that are...

(a) 3 cm from point T.
(b) 5 cm from point V.
(c) 6 cm from point R.
(d) 3 cm from point T and 5 cm from point V.

**2** Use a compass to find the number of equal sides on the each triangle.

(a)

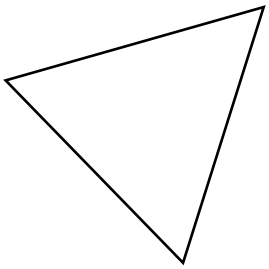

(b)

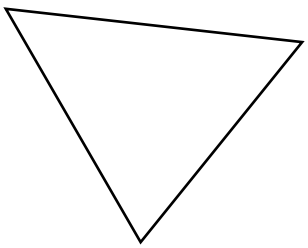

Answers: 1 (a) Q, S, U (b) R, U, X (c) P, W (d) U 2 (a) 2 equal sides (b) 0 equal sides.

© 2022 Singapore Math Inc. This document may be printed for use with **Dimensions Math**® instructional materials.